AIR FORCE SCHOOL BAGDOGRA

Dear Parents
The syllabus of Mathematics for this week of June is Lesson 3 – How Much You Can Carry (Pages21, 22 and 23)

The following are the study materials attached:

1. Pdf of the lesson –Pages 21, 22, and 23

2. Assignments (H.W)

3. Today's C.W dated 29.6.20-(Pg-23) **Match the picture of the animal with the thing it can carry.**

Kindly help your child to go through the study materials and complete the work in the notebook. Please ensure that all the work right from lesson 1 is completed in the notebook. We hope you will enjoy the new teaching learning experience.

STAY SAFE!

Chhotu Monkey and the Carrots

Chikky and Micky rabbits saw a bag. It had carrots in it.

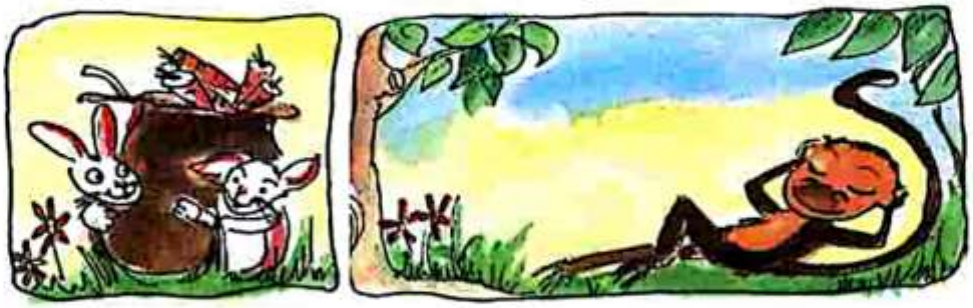

Chikky and Micky started fighting.

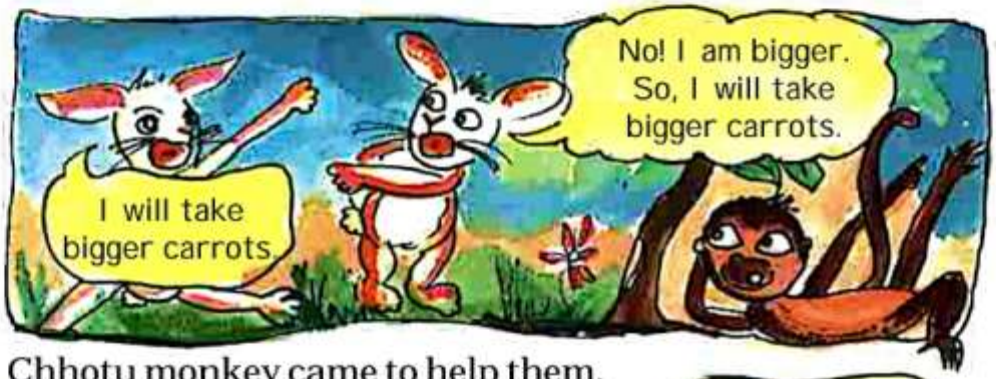

Chhotu monkey came to help them.

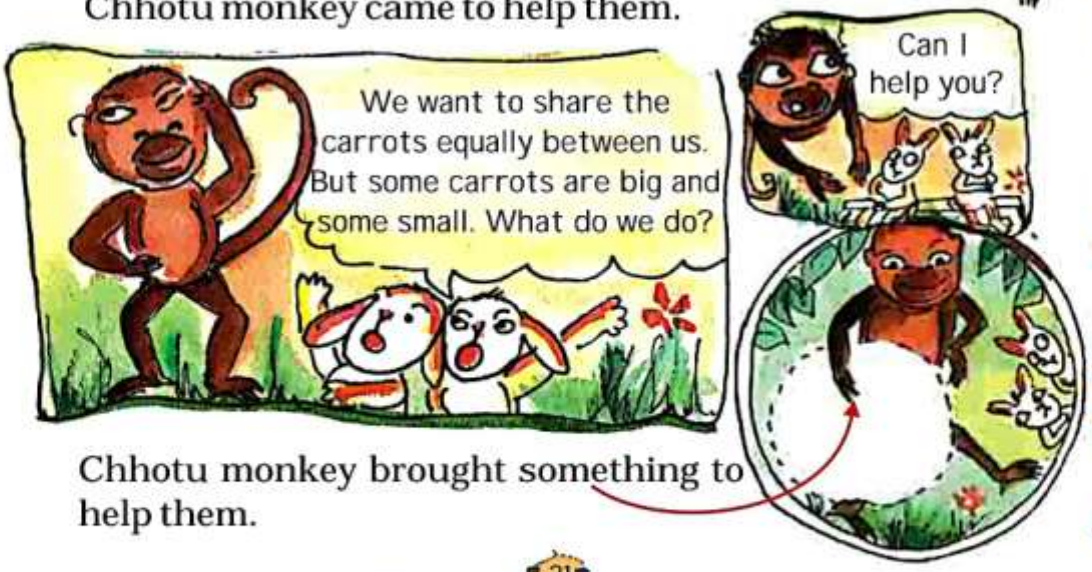

Chhotu monkey brought something to help them.

- Guess and tell what Chhotu monkey used to help Chikky and Micky. Draw a picture of it in the monkey's hand.

Find Out

- Your parents buy carrots for the family. How much do they buy at one time?
- How does the vegetable seller weigh the carrots?

How Much Can Simran Carry?

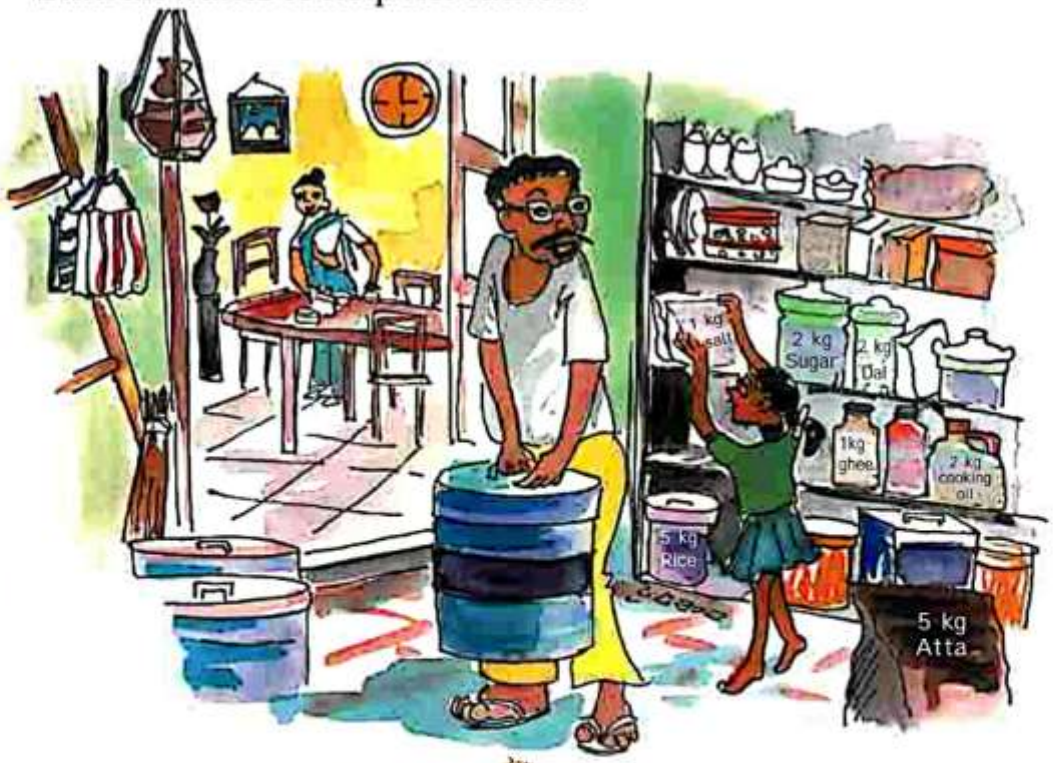

Simran's father needs to move some things from the store of their house to the kitchen.

Simran wants to help her father.

- Guess which bags Simran can carry.

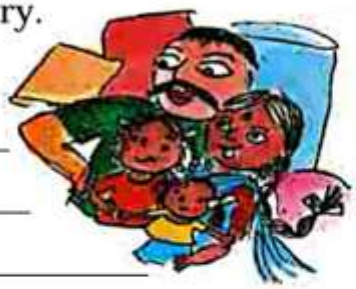

- Guess who can carry what —

  a) Her father? 5 Kg Atta
  b) Her mother? 5 Kg Rice
  c) Her younger sister? 1 Kg Salt
- Can Simran carry any two of these bags together? No

  If yes, which ones? _____
- Which bags can you carry? Guess. 1Kg Salt,1Kg Ghee

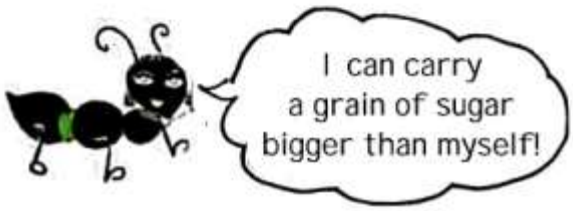

- Match the picture of the animal with the thing it can carry.

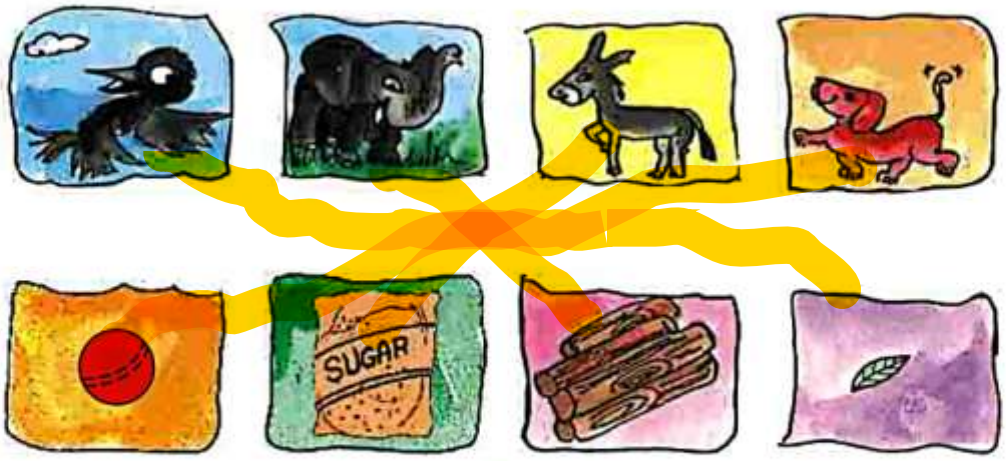

ASSIGNMENTS

1. Fill in the blanks using the word lighter or heavier:

a. A football is _____ than a pen.

b. A pillow is _____ than a mattress.

c. An orange is _____ than a watermelon.

d. A cricket ball _____ than a marble.

e. A coat is _____ than a shirt

f. A balloon is _____ than a book.

g. A pen is _____ than a feather.

h. A wheel is _____ than a button

i. A needle is _____ than a sword.

j. A school bag is _____ than a pencil box.

1. Draw and colour four pairs of objects of your choice – one heavy and one light.

Heavy	Heavy
Light	Light

Heavy	Heavy
Light	Light